Addition Fun

Find the missing number to make the addition correct!

1. 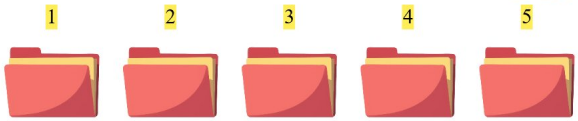

+ 4 = 9 | 5 + 4 = 9

2. 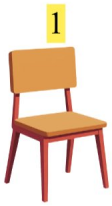

+ 1 = 2 | 1 + 1 = 2

3. 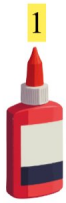

+ 3 = 4 | 1 + 3 = 4

4. 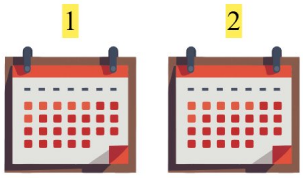

+ 1 = 3 | 2 + 1 = 3

5. 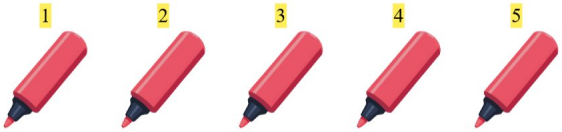

+ 2 = 7 | 5 + 2 = 7

6. 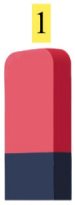

+ 4 = 5 | 1 + 4 = 5

Made with LessonCraftStudio.com