Addition Fun

Find the missing number to make the addition correct!

1. 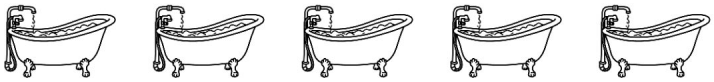 + ___ = 6

2. 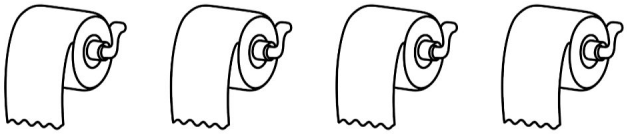 + ___ = 8

3. 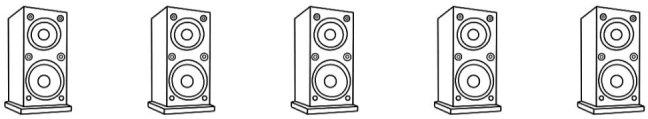 + ___ = 10

4. 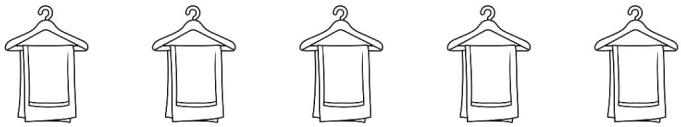 + ___ = 8

5. 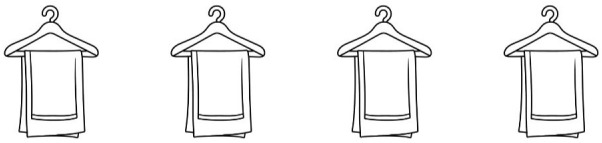 + ___ = 9

6. 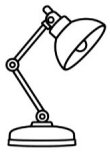 + ___ = 3

Made with LessonCraftStudio.com