Addition Fun

Find the missing number to make the addition correct!

1. 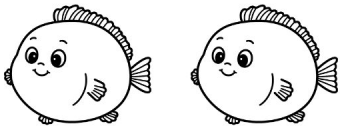 + ___ = 5

2. 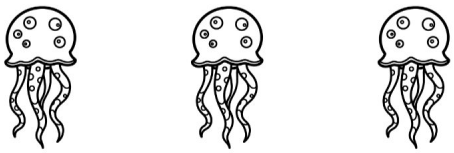 + ___ = 6

3. 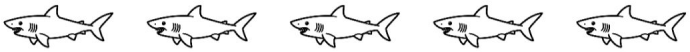 + ___ = 10

4. 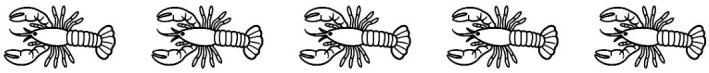 + ___ = 9

5. 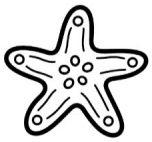 + ___ = 5

6. 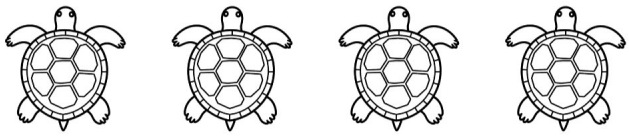 + ___ = 5

Made with LessonCraftStudio.com