Addition Fun

Find the missing number to make the addition correct!

1. 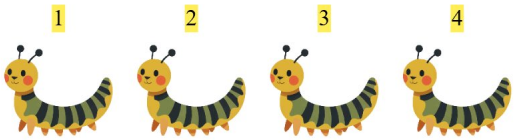

+ 1 = 5 | 4 + 1 = 5

2. 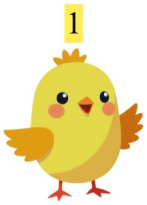

+ 5 = 6 | 1 + 5 = 6

3. 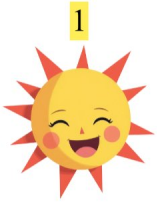

+ 5 = 6 | 1 + 5 = 6

4. 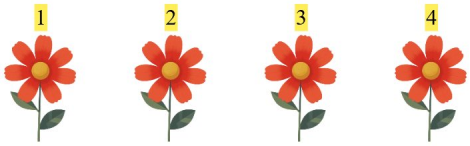

+ 5 = 9 | 4 + 5 = 9

5. 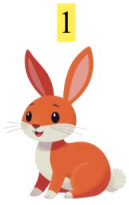

+ 3 = 4 | 1 + 3 = 4

6. 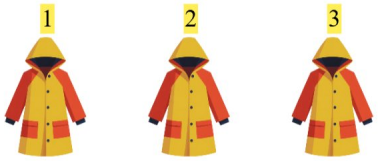

+ 2 = 5 | 3 + 2 = 5

Made with LessonCraftStudio.com