Addition Fun

Add the numbers and write your answers!

1. 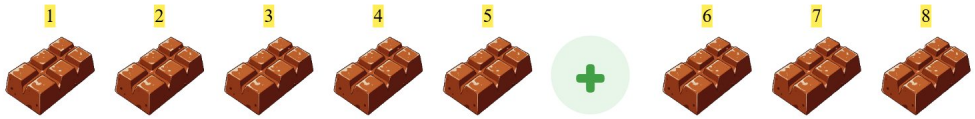

5 + 3 = 8

2. 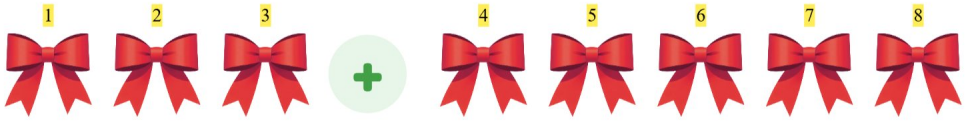

3 + 5 = 8

3. 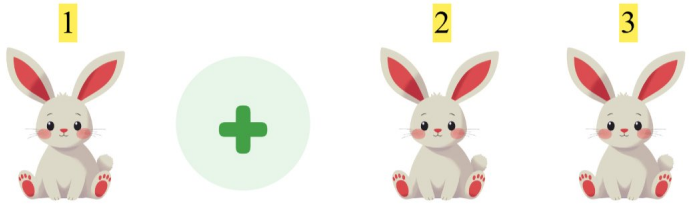

1 + 2 = 3

4. 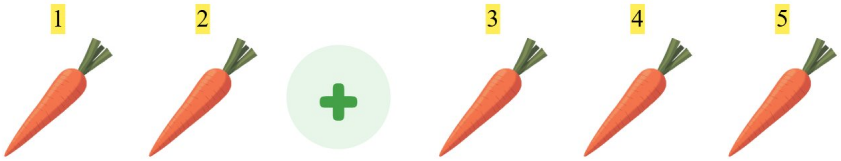

2 + 3 = 5

5. 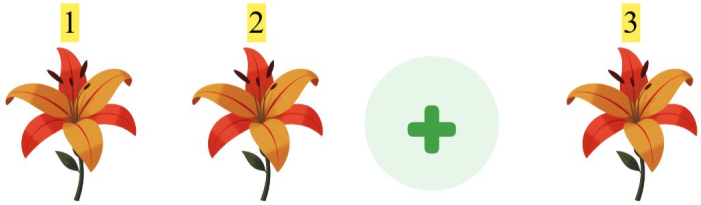

2 + 1 = 3

6. 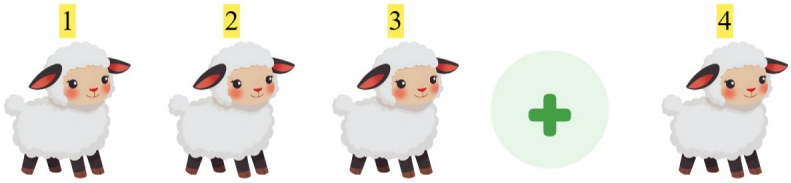

3 + 1 = 4

Made with LessonCraftStudio.com