Addition Fun

Count the images, add the number, and write your answer!

1. 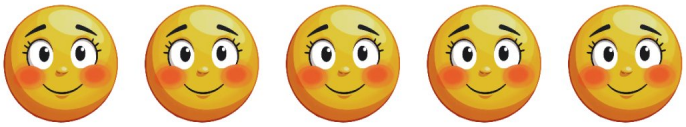 + 1 = ____

2. 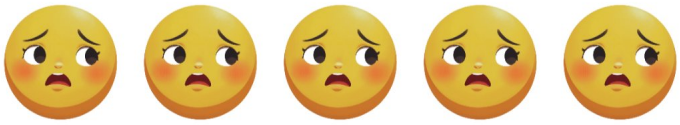 + 1 = ____

3. 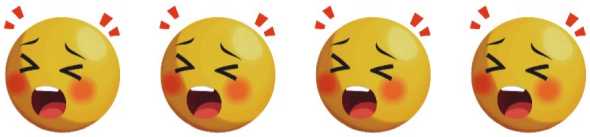 + 5 = ____

4. 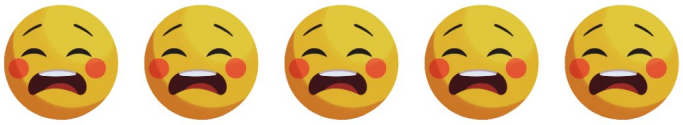 + 1 = ____

5. 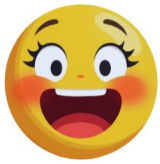 + 1 = ____

6. 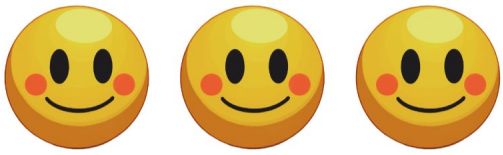 + 2 = ____

Made with LessonCraftStudio.com