Code Breaker Addition

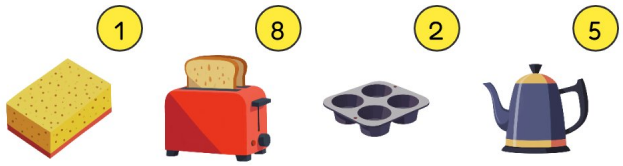

Crack the code! Find the number for each symbol and solve!

1. 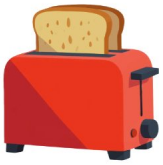 + 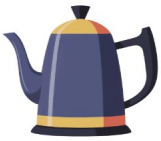 = ☐

2. 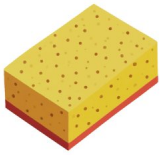 + 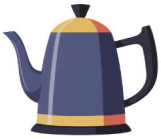 = ☐

3. 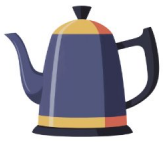 + 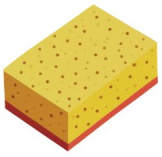 = ☐

4. 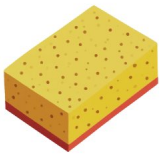 + 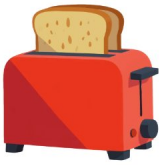 = ☐

5. 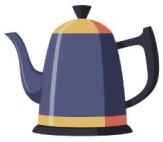 + 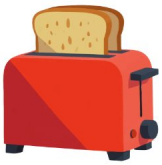 = ☐

Made with LessonCraftStudio.com