Code Breaker Addition

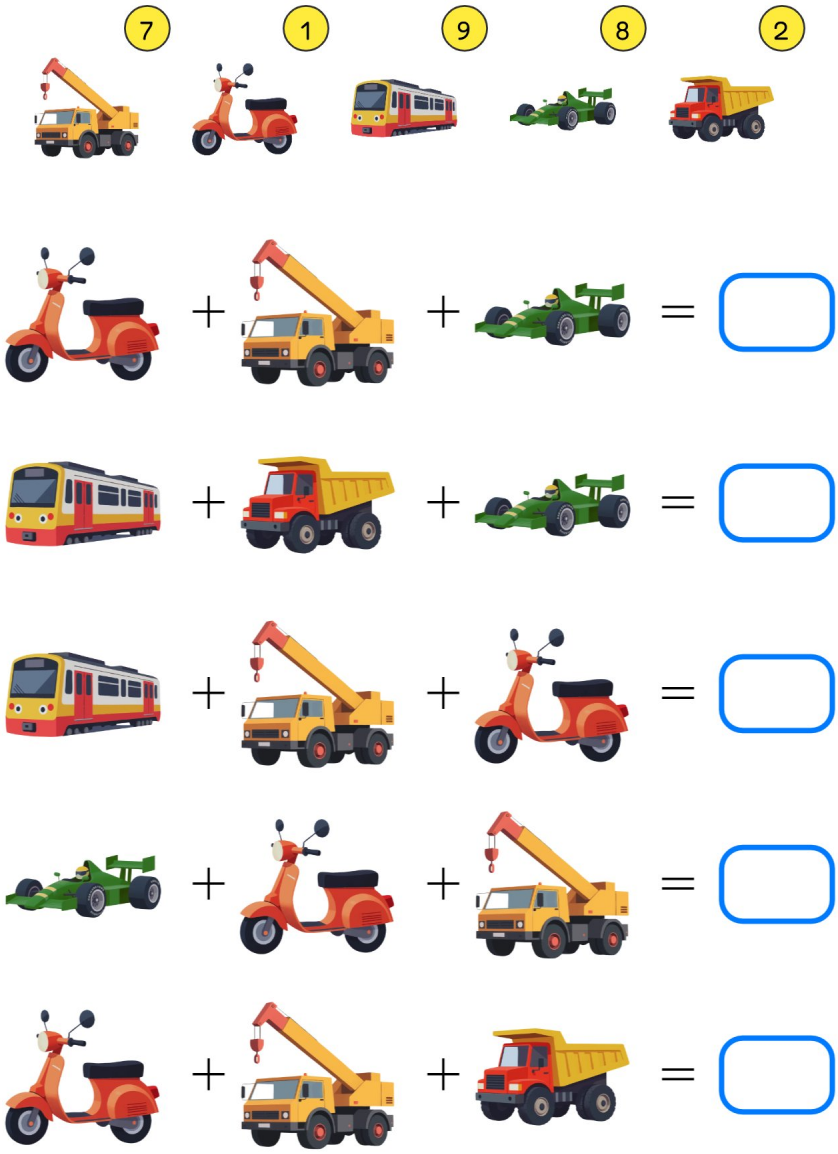

Crack the code! Find the number for each symbol and solve!

Made with LessonCraftStudio.com